1. Wendy has 7 strawberries. Carter has 11 strawberries.

Wendy's strawberries

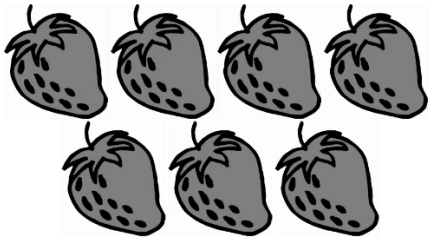

Carter's strawberries

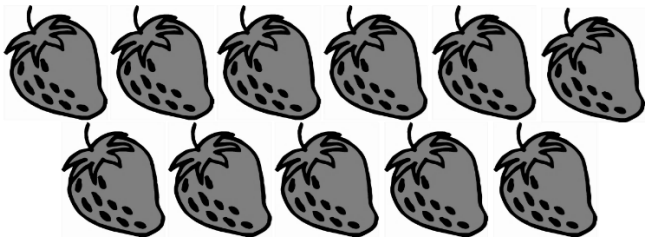

How many fewer strawberries does Wendy have than Carter?

A 4 strawberries

B 5 strawberries

C 6 strawberries

2.

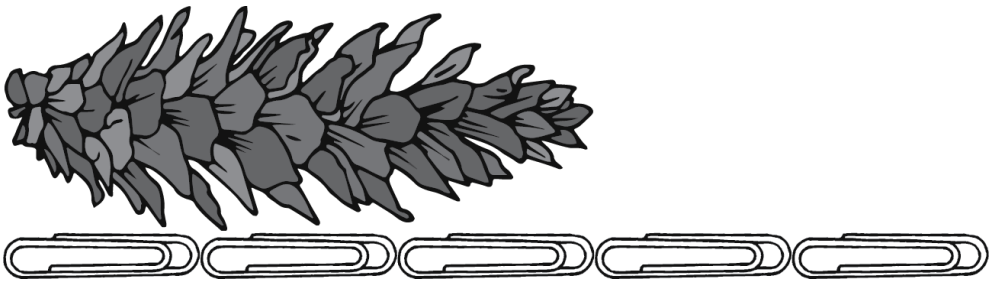

***About* how many paper clips long is the pinecone?**

A 2 paper clips

B 3 paper clips

C 4 paper clips

3. Which coin has a value of 10¢?

A 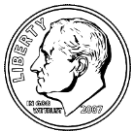

B 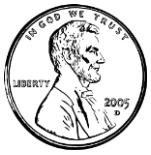

C 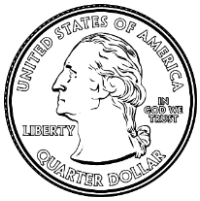

4.

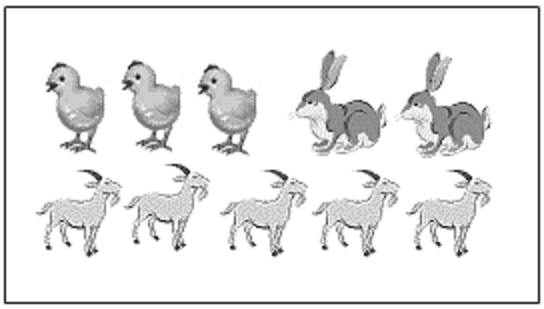

At the zoo, Matthew sees 3 chicks, 2 rabbits, and 5 goats.

How many total animals does Matthew see?

A 8 animals

B 10 animals

C 11 animals