**1.**

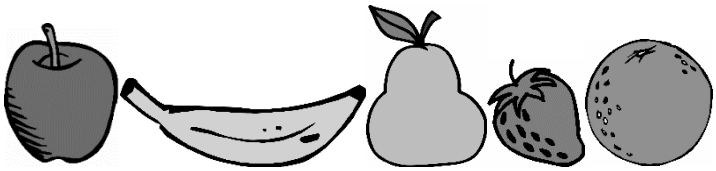

**Look at the line of fruits.**

**Which comes *last* in the line of fruits?**

A 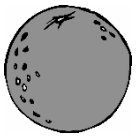

B 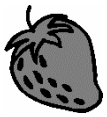

C 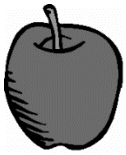

**2. Which number is more than 7?**

A 5

B 7

C 9

## 3. Which picture shows a bone beside a dog?

A

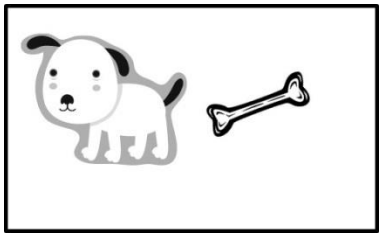

B

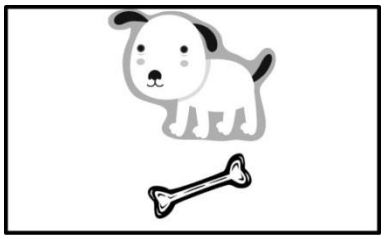

C

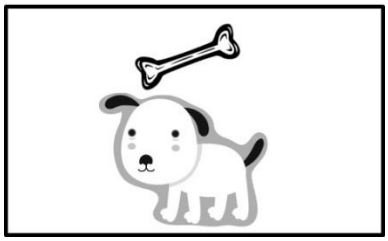

## 4.

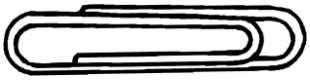

Which word *best* describes the weight of a paper clip?

A wide

B light

C heavy